**Problem 7.** Study the transparent forms. In the blank shapes below, create eight different designs. Use shaded areas to develop three-dimensional images as shown in the examples. Develop your designs using freehand sketching only.

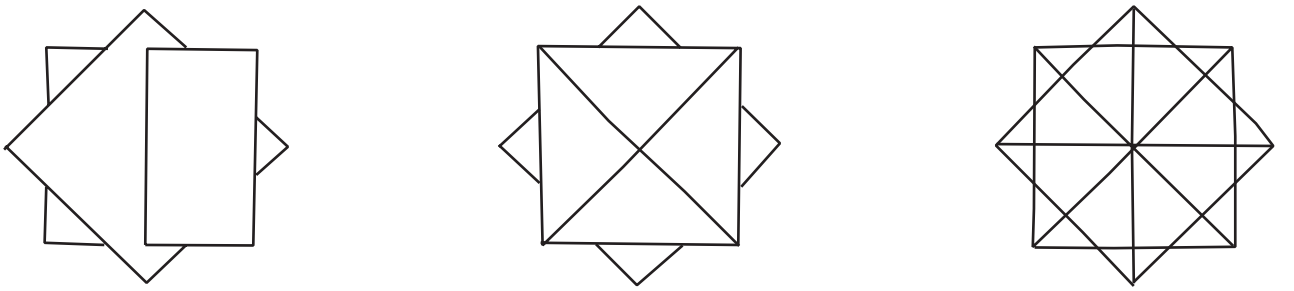

TRANSPARENT FORMS

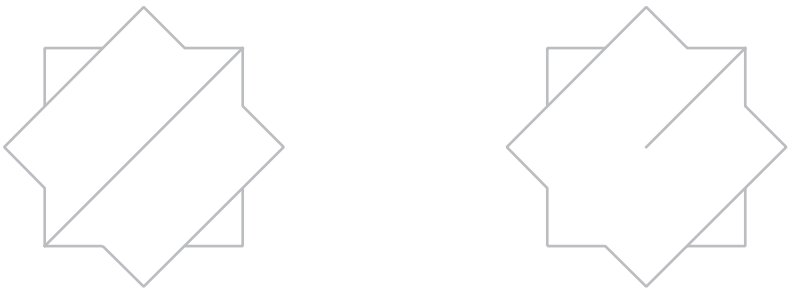

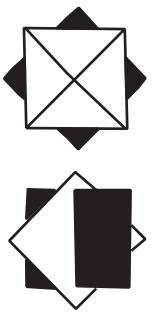

EXAMPLES

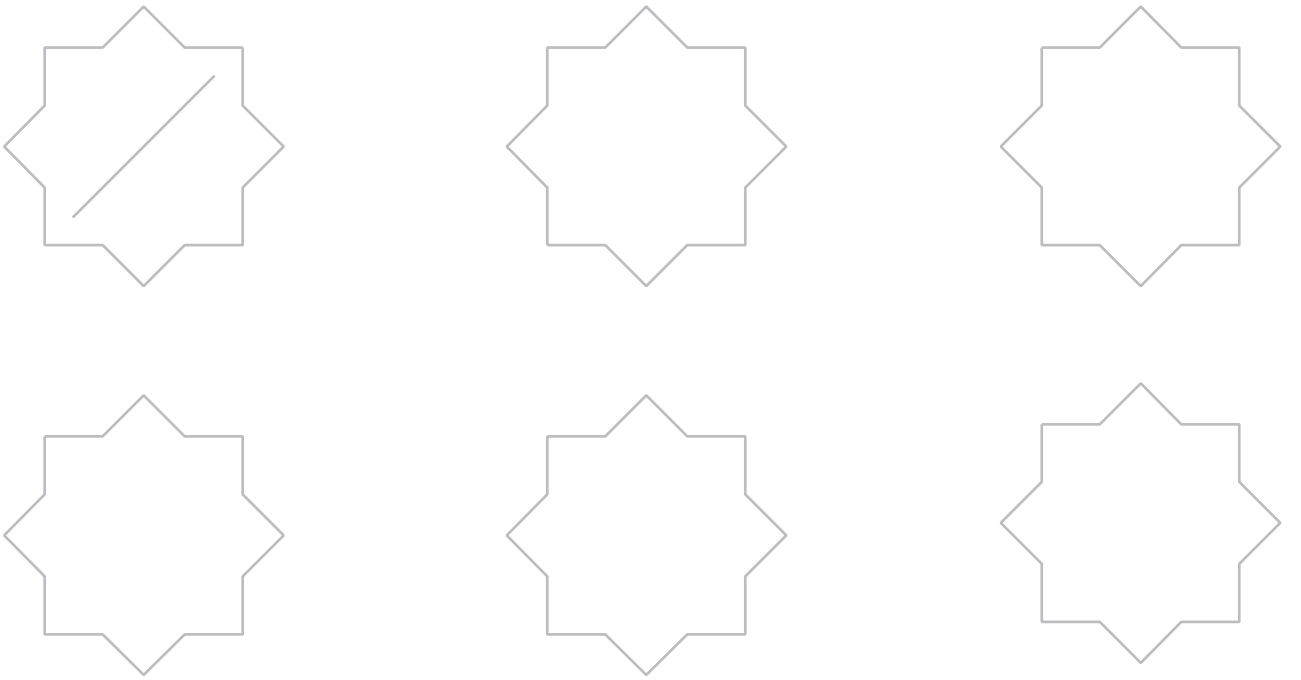

BUILDING VISUAL POWERS WITH MONDRIAN FORMS